Name

Spatial changes in biomes, habitats and animal migration patterns

Biomes

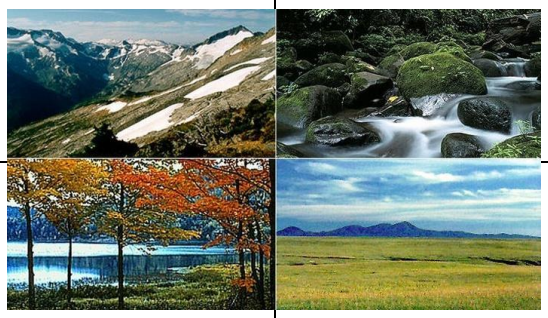

Place	Process
Power	Possibility

Habitats

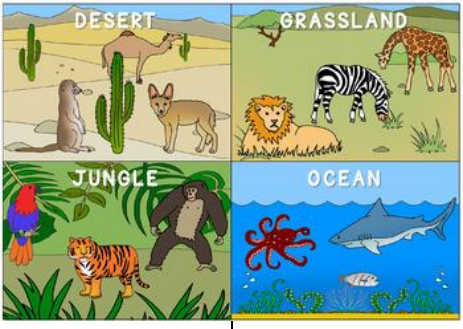

Place	Process
Power	Possibility

http://www.ibgeographypods.org/b-consequences-of-global-climate-change.html

Name

Animal Migratory Patterns

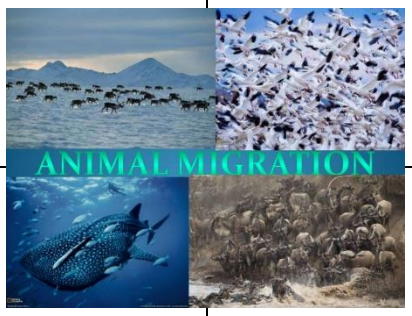

Place	Process
Power	Possibility

Task 3 - Describe the movements on either of the two maps embedded on ibgeographypods and try to use prior knowledge to explain that movement in particular thinking about where the largest corridors of movement seem to be concentrated, the general direction of movement and linking in to the map showing shifting biomes in the previous section.

http://www.ibgeographypods.org/b-consequences-of-global-climate-change.html