Name

IB Geography – Patterns of Oil Consumption & Production

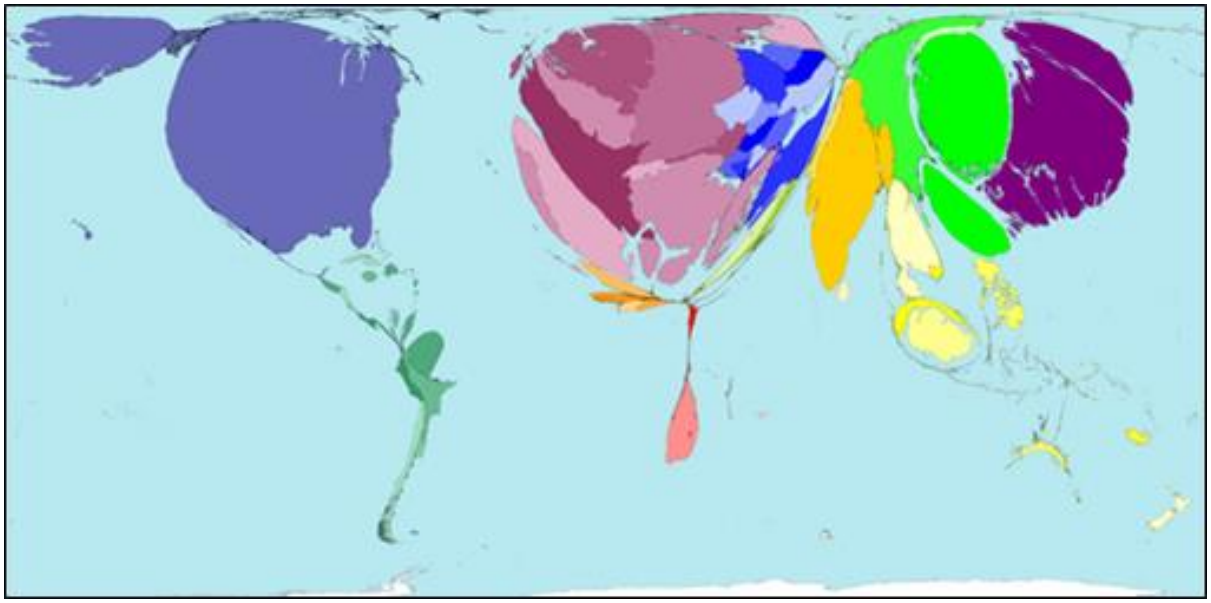

Study the two inflated/deflated maps below. One Shows Crude Petroleum Exports. The other shows Crude Petroleum Imports

Which one is which? Use evidence from the maps and your own knowledge and understanding to explain the differences making reference to specific regions and distortion.

Title: _____

How do I know this? Refer to at least three places / populations / level of development.

https://www.ibgeographypods.org/a-global-trends-in-consumption.html

Name

Title: _____

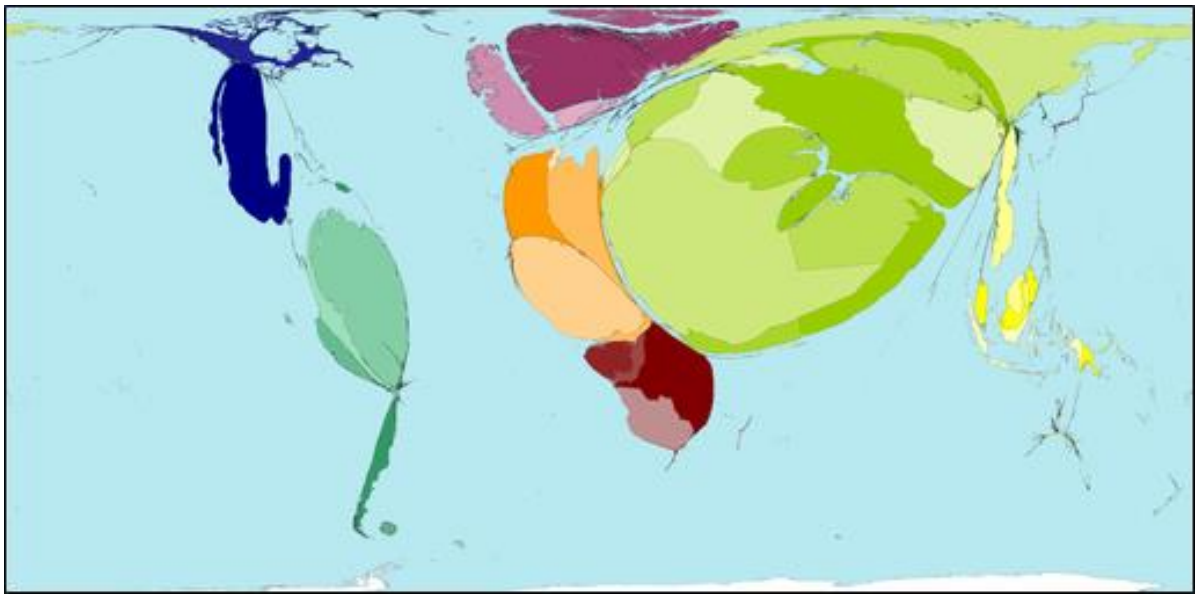

How do I know this? Refer to at least three places / populations / level of development.

Rank	Top Oil Producing Nations	Rank	Top Oil Consuming Nations
1		1	
2		2	
3		3	
4		4	
5		5	

Oil Producing Nations - Is there a pattern in terms of geographic location?

https://www.ibgeographypods.org/a-global-trends-in-consumption.html

Name

Oil Consuming Nations – Comment on disparities between the consumers and what they produce?

Advantages of Fossil Fuels	Disadvantages of Fossil Fuels
1	1
2	2
3	3
4	4
5	5

Key piece of information from this lesson

https://www.ibgeographypods.org/a-global-trends-in-consumption.html